	INDIAN SCHOOL AL WADI AL KABIR	
Class: X	**Department: SCIENCE 2023 – 24** **SUBJECT: PHYSICS**	**Date of submission:** **20.08.2023**
Worksheet No: 2 **WITH ANSWERS**	**CHAPTER: LIGHT REFLECTION AND REFRACTION -PART 2**	**Note:** **A4 FILE FORMAT**
NAME OF THE STUDENT	**CLASS & SEC:**	**ROLL NO.**

OBJECTIVE TYPE QUESTIONS

1.

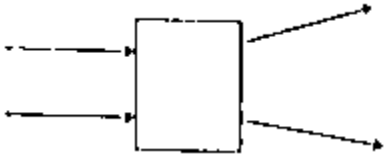

The following diagram shows the use of an optical device to perform an experiment of light. As per the arrangement shown, the optical device is likely to be a;

(a) Concave mirror (b) Concave lens
(c) Convex mirror (d) Convex lens

2.

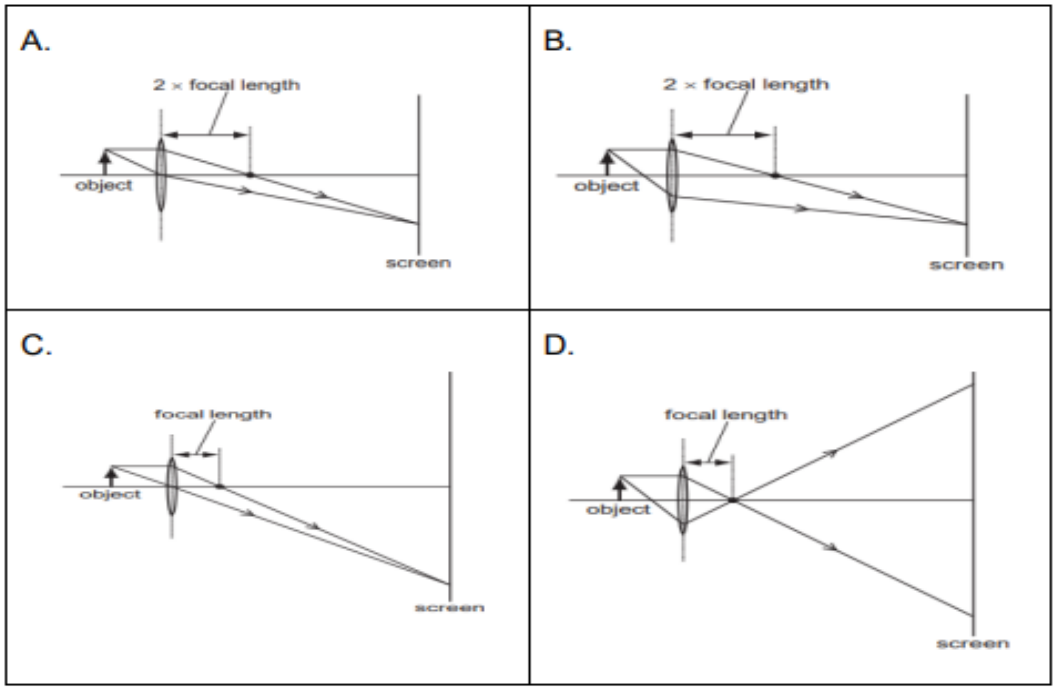

Which diagram shows image formation of an object on a screen by a converging lens?

3.

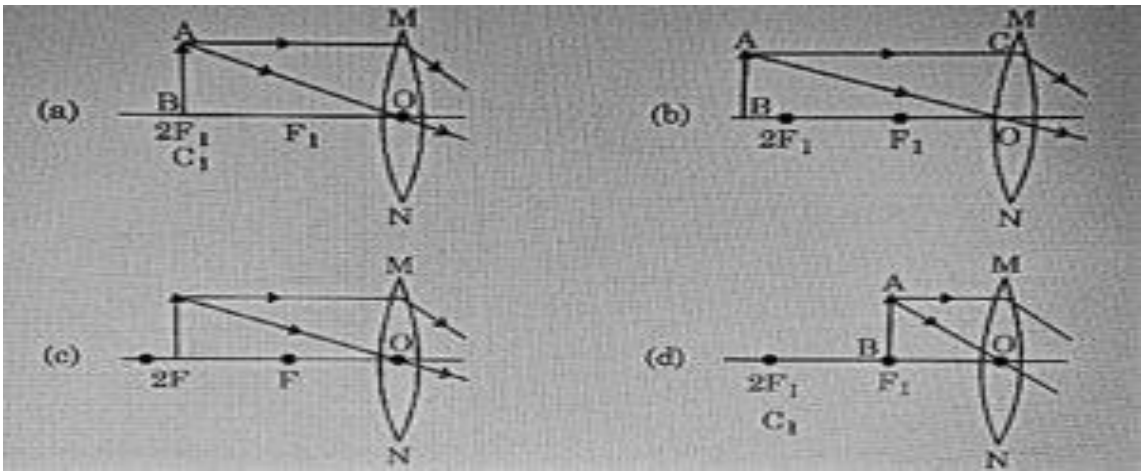

A student wants to obtain magnified image of an object AB as on a Screen. Which one of the following arrangements shows the correct position of AB for him/her to be successful?

4. A ray of light starting from air passes through medium A of refractive index 1.50, enters medium B of refractive index 1.33 and finally enters medium C of refractive index 2.42. If this ray emerges out in air from C, then for which of the following pairs of media the bending of light least?

(a) air-A (b) A-B (c) B-C (d) C-air

5.

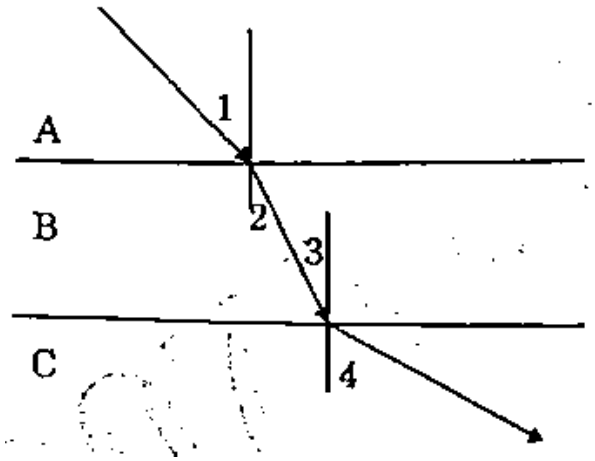

A ray of light is incident as shown. If A, B and C are three different transparent media, then which among the following options is true for the given diagram?

(a) ∠ 1 > ∠ 4
(b) ∠ 1 < ∠ 2
(c) ∠ 3 = ∠ 2
(d) ∠ 3 > ∠ 4

6. A converging lens forms a three times magnified image of an object, which can be take on a screen. If the focal length of the lens is 30 cm, then the distance of the object from the lens is?
   a. -55cm b. -50cm c. -45cm d. -40cm
7. The refractive index of medium A is 1.5 and that of medium B is 1.33. If the speed of light in air is 3 x 108 m/s, what is the speed of light in medium A and B respectively?
   (a) 2 x 10^8 m/s and 1.33 x 10^8 m/s
   (b) 1.33 x 10^8 m/s and 2x 10^8 m/s
   (c) 2.25 x 10^8 m/s and 2 x 10^8 m/s
   (d) 2 x 10^8 m/s and 2.25 x 10^8 m/s
8. Convex lens focus a real, point sized image at focus, the object is placed
   a. At focus b. Between F and 2F
   c. At infinity d. At 2F
9. A divergent lens will produce
   (a) always real image
   (b) always virtual image
   (c) both real and virtual image
   (d) none of these
10.

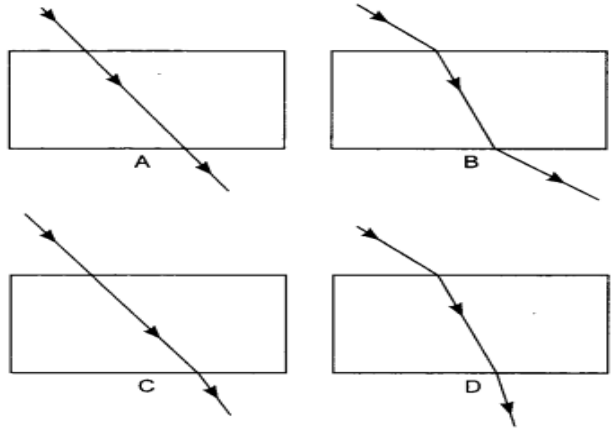

The path of a ray of light coming from air passing through a rectangular glass slab traced by four students are shown as A, B, C and D in figure. Which one of them is correct?

   (a) A (b) B
   (c) C (d) D

ASSERTION AND REASONING

DIRECTION: In the following questions, a statement of assertion (A) is followed by a statement of reason (R). Mark the correct choice as:
(a) Both assertion (A) and reason (R) are true and reason (R) is the correct explanation of assertion (A).

(b) Both assertion (A) and reason (R) are true but reason (R) is not the correct explanation of assertion (A).
(c) Assertion (A) is true but reason (R) is false.
(d) Assertion (A) is false but reason (R) is true.
(e) Both Assertion and Reason are false.

11. Assertion : Higher is the refractive index of a medium or denser the medium, lesser if the velocity of light in that medium.
    Reason : Refractive index is directly proportional to velocity.
12. Assertion : Refractive index has no units.
    Reason : The refractive index is a ratio of two similar quantities.

TWO MARKS TYPE QUESTIONS

13. Find the power of a convex lens which forms a real and inverted image of magnification -1 of an object placed at a distance of 20 cm from its optical centre.
14. What is the velocity of light in a glass slab of refractive index 1.5?

THREE MARKS TYPE QUESTIONS

15. Define power of a lens. The focal length of a lens is - 10 cm. Write the nature of the lens and find its power. If an object is placed at a distance of 20 cm from the optical centre of this lens, according to the New Cartesian Sign Convention, what will be the sign of magnification in this case? CBSE 2023
16. One student uses a lens of focal length +50 cm and another −50 cm. State the nature and find the power of each lens. Which of the two lenses will always give a virtual and diminished image irrespective of the position of the object?
17. A student wants to project the image of a candle flame on the walls of school laboratory by using a lens:
    (a) Which type of lens should he use and why?
    (b) At what distance in terms of focal length 'F' of the lens should he place the candle flame so as to get (i) a magnified, and (ii) a diminished image respectively on the wall?
    (c) Draw ray diagram to show the formation of the image in each case?

FIVE MARKS TYPE QUESTIONS

18. (i) Define the following terms:
    (a) Power of a lens
    (b) Principal focus of a concave mirror

    (ii) Write the relationship among the object distance (u), image distance (v) and the focal length (f) of a

    (a) Spherical lens
    (b) Spherical mirror

(iii) An object is placed at a distance of 10 cm from optical centre of a convex lens of focal length 15 cm. Draw a labelled ray diagram to show the formation of image in this case.

19. State the law of refraction of light that defines the refractive index of a medium with respect to the other. Express it mathematically. How is the refractive index of any medium 'A' with respect to a medium 'B' related to the speed of propagation of light in two media A and B? State the name of this constant when one medium is vacuum or air. The refractive indices of glass and water with respect to vacuum are 3/2 and 4/3 respectively. If the speed of light in glass is 2×10^8, find the speed of light in(i) vacuum, (ii)water.

<u>CASE STUDY QUESTIONS/PASSAGE BASED QUESTIONS</u>

20.

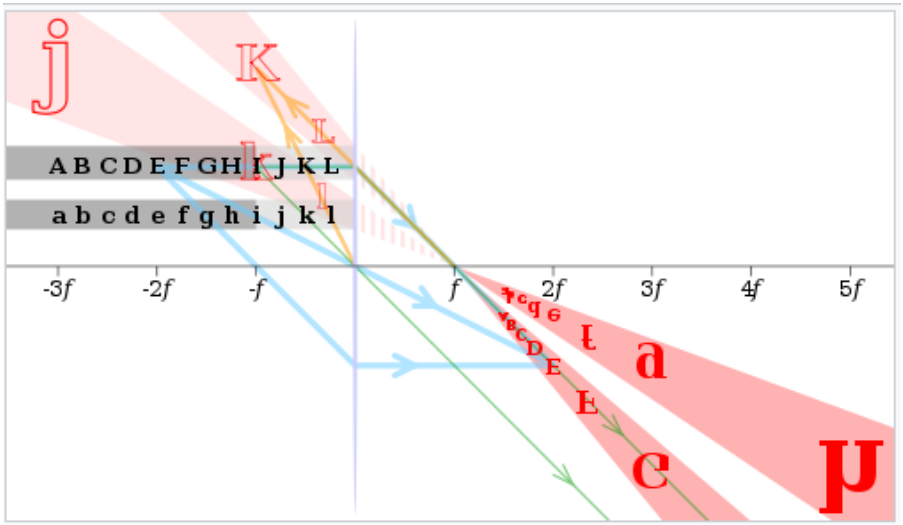

Study the following and answer the four questions from (i) to (iv).

In the figure, images of black letters in a thin convex lens of focal length f are shown in red. Selected rays are shown for letters E, I and K in blue, green and orange, respectively. Note that E (at 2f) has an equal-size, real and inverted image; I (at f) has its image at infinity; and K (at f/2) has a double-size, virtual and upright image.

i. The image formed by a convex lens can be
   a) virtual and magnified b) virtual and diminished
   c) virtual and of same size d) virtual image is not formed

ii. When the object is placed between f and 2f of a convex lens, the image formed is
   a) at f b) at 2f
   c) beyond 2f d) between O and f

iii. If an object is placed 21 cm from a converging lens, the image formed is slightly smaller than the object. If the object is placed at a distance of 19 cm from the lens, the image formed is slightly larger than the object. The approximate focal length of the lens is:

a) 20 cm b) 18 cm
c) 10 cm d) 5 cm

iv. Which of the following statements is true?
a) A convex lens has 4 dioptre power having a focal length 0.25 m
b) A convex lens has -4 dioptre power having a focal length 0.25 m
c) A concave lens has 4 dioptre power having a focal length 0.25 m
d) A concave lens has -4 dioptre power having a focal length 0.25 m

21.

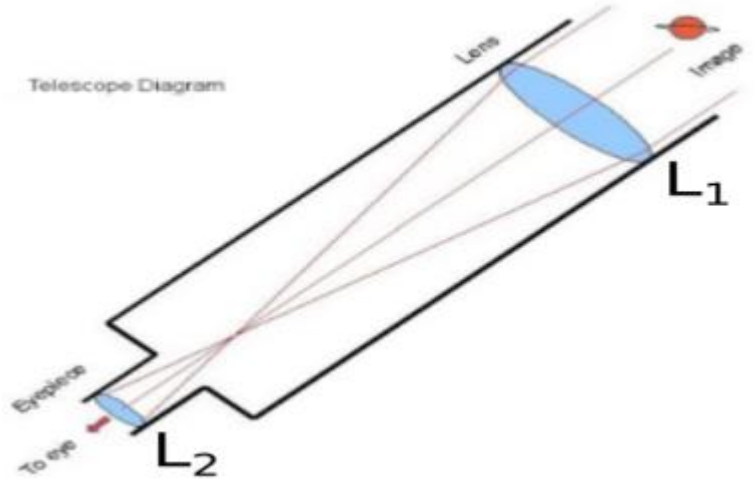

Read the following and answer any four questions from 19 (i) to 19 (v)

Suman wanted to see the stars of the night sky. She knows that she needs a telescope to see those distant stars. She finds out that the telescopes, which are made of lenses, are called refracting telescopes and the ones which are made of mirrors are called reflecting telescopes.

So she decided to make a refracting telescope. She bought two lenses, L1 and L2. out of which L1 was bigger and L2 was smaller. The larger lens gathers and bends the light, while the smaller lens magnifies the image. Big, thick lenses are more powerful. So to see far away, she needed a big powerful lens. Unfortunately, she realized that a big lens is very heavy. Heavy lenses are hard to make and difficult to hold in the right place. Also 1x 4 8 since the light is passing through the lens, the surface of the lens has to be extremely smooth. Any flaws in the lens will change the image. It would be like looking through a dirty window

i. Based on the diagram shown, what kind of lenses would Suman need to make the telescope?

a) Concave lenses b) Convex lenses c) Bifocal lenses d) Flat lenses

ii. If the powers of the lenses L1 and L2 are in the ratio of 4:1, what would be the ratio of the focal length of L1 and L2?

a) 4:1 b) 1:4 c) 2:1 d) 1:1

iii. What is the formula for magnification obtained with a lens?

a) Ratio of height of image to height of object
b) Double the focal length.

c) Inverse of the radius of curvature.
d) Inverse of the object distance.

iv. Suman did some preliminary experiment with the lenses and found out that the magnification of the eyepiece (L2) is 3. If in her experiment with L2 she found an image at 24 cm from the lens, at what distance did she put the object?

a) 72 cm b) 12 cm c) 8 cm d) 6 cm

v. Suman bought not-so-thick lenses for the telescope and polished them. What advantages, if any, would she have with her choice of lenses?

a) She will not have any advantage as even thicker lenses would give clearer images.
b) Thicker lenses would have made the telescope easier to handle.
c) Not-so-thick lenses would not make the telescope very heavy and also allow considerable amount of light to pass.
d) Not-so-thick lenses will give her more magnification.

22. Analyse the following observation table showing a variation of image-distance (v) with object-distance (u) in case of a convex lens and answer the questions that follow without doing any calculations: CBSE 2016

S. No.	Object distance u (cm)	Image distance v (cm)
1	-90	+18
2	-60	+20
3	-30	+30
4	-20	+60
5	-18	90
6	-10	100

(a) What is the focal length of the convex lens? Give a reason to justify your answer.

(b) Write the serial number of the observation which is not correct. On what basis have you arrived at this conclusion?

(c) Select an appropriate scale and draw a ray diagram for the observation at S.No.4. Also, find the approximate value of magnification.

ANSWER KEY	
1	(b) Concave lens
2	C

3	C
4	(b) A-B
5	**(c) ∠ 3 = ∠ 2**
6	d. -40cm
7	(d) 2 x 10^8 m/s and 2.25 x 10^8 m/s
8	c. At infinity
9	(b) always virtual image
10	(b) B
11	(c)Assertion (A) is true but reason (R) is false.
12	(a) Both assertion (A) and reason (R) are true and reason (R) is the correct explanation of assertion (A).
13	Ans: A convex lens forms an image of magnification -1 when the object is placed at 2F, . For focal length, f, we have, 2f=20cm f=10cm=0.1m Power of lens, P=1/f =1/0.1=10 D
14	we know that refractive index $n = \frac{speed\,of\,light\,in\,vacuum}{speed\,of\,light\,in\,medium}$ where $c = 3 \times 10^8 m/s$ $1.5 = \frac{c}{v}$ $v = \frac{3 \times 10^8}{1.5}$ $v = 2 \times 10^8 m/s$
15	The degree of convergence and divergence provided by a lens is called the power of the lens. / The power of a lens is given by the reciprocal of its focal length. Concave lens P=100/f= 100/-10=-10D Magnification- positive
16	Ans:- The first lens of focal length f =+50 cm, is a **convex** lens. The second lens of focal length f=−50 cm is a **concave** lens. Power of the convex lens, $P_1 = \frac{1}{f_1} = \frac{1}{+0.5\text{ m}} = +2\text{ D}$ Power of the concave lens, $P_2 = \frac{1}{f_2} = \frac{1}{-0.5\text{ m}} = -2\text{ D}$ The **concave** lens always gives a virtual and diminished image irrespective of the object's position.

17	**Ans:-** a) The student should use a convex lens because with the help of convex lens, he would be able to project image on the walls because convex lens will form a real image. b) (i) In order to form a magnified image on the wall, the candle flame should be placed between F and 2F from the lens. (ii) In order to form a diminished image on the wall, the candle flame should be placed at a distance greater than 2F from the lens. 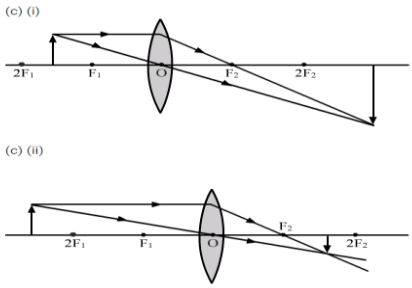
18	i. a) The power of a lens is defined as the reciprocal of the focal length. b) Light rays that are parallel to the principal axis of a concave mirror converge at a specific point on its principal axis after reflecting from the mirror. This point is known as the principal focus of the concave mirror. ii. a. 1/f=1/v- 1/u b. 1/f=1/v+1/u iii. Given: u=-10cm $f = 15\ m$ Now the distance of the image formed: 1/f=1/v- 1/u 1/15=1/v+1/10 v=-30cm negative sign denotes that the image is formed on the same side of the object and is virtual erect and magnified 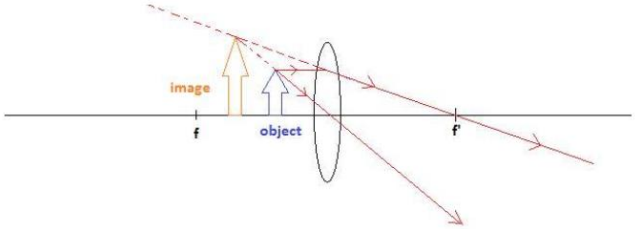
19	Ans:-The second law of refraction is also known as Snell's law of refraction and it states that the ratio of sine of the angle of incidence to the sine of refraction is constant for a given pair of media. It establishes a relation between angle of incidence and angle of refraction. It can be expressed mathematically as follows :

	$\frac{\sin i}{\sin r} = n$ n is constant and is known as refractive index. The refractive index of any medium 'A' with respect to a medium 'B' related to the speed of propagation of light in two media A and B can be written as follows: ${}_{B}n_{A} = \frac{v_B}{v_A}$ Let, absolute refractive index of glass, $n_g = \frac{3}{2}$. Absolute refractive index of water, $n_w = \frac{4}{3}$ Speed of light in glass, $v_g = 2 \times 10^8$ m/s (i) Speed of light in vacuum, $n_g = \frac{c}{v_g}$ $c = n_g \times v_g = \frac{3}{2} \times 2 \times 10^8 = 3 \times 10^8$ m/s. (ii) Speed of light in water, $n_w = \frac{c}{v_w}$ $v_w = \frac{c}{n_w} = \frac{3 \times 10^8}{\left(\frac{4}{3}\right)} = 2.25 \times 10^8$ m/s.
20	i. a) virtual and magnified ii. c) beyond 2f iii. c) 10 cm iv. a) A convex lens has 4 dioptre power having a focal length 0.25 m
21	(i) b) Convex (ii) P=1/f $P_1=1/f_1$ and $P_2=1/f_2$ $P_1/P_2=4/1$, hence $(1/f_1)/(1/f_2) = 4/1$ Hence $f_1/f_2=1/4$ b) ¼ (iii) a) Ratio of height of image to height of object (iv) m=v/u 3=24/u Hence u = 8cm c) 8 cm (v) c) Not-so-thick lenses would not make the telescope very heavy and they will also allow considerable amount of light to pass through them.
22	(a) From S. No- 3, we can say that the radius of curvature of the lens is 30 cm because when an object is placed at the centre of curvature of a convex lens, its image is formed on the other side of the lens at the same distance from the lens.

	And, we know that focal length is half of the radius of curvature. Thus, the focal length of the lens is +15 cm. (b) S. No- 6 is not correct as the object distance is between focus and pole so for such lenses the image formed. is always virtual but in this case, a real image is forming as the image distance is positive. (c) Approximate value magnification for distance object - 20 cm and image distance +60 cm is 3. 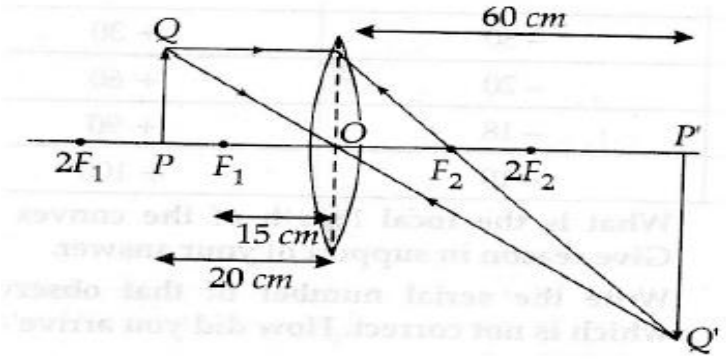

Prepared by : MS. VIPINA GANGADHARAN	Checked by: HOD – SCIENCE & FRENCH